Please be aware: This paper and its contents are strictly copyright. Any unauthorised reproduction, modification, distribution, display, transmission or publication of this paper or any content contained herein is illegal and is expressly prohibited.

The London 11+ Consortium

The London 11+ Consortium
Entrance Test Familiarisation Booklet

Information

This familiarisation booklet is designed to inform parents and candidates about the Entrance Test in order to:

- Give a feel for the appearance of the actual assessment
- Introduce some of the symbols and phrases used in the assessment
- Inform parents and candidates of the invigilation procedure
- Indicate the range of disciplines that will be tested
- Highlight the range of answer formats used in the assessment.

This booklet also includes examples to indicate the range of skills required to complete the assessment and the manner in which questions are answered. This familiarisation booklet is NOT definitive and the inclusion of any question types does not guarantee that they will be found in the final assessment.

Please note: There are no practice test papers for this assessment: This familiarisation booklet is the only official resource available for this assessment.

Information about the answer sheets

- The answer sheet that you will complete in the assessment will be scanned by a computer and therefore it is very important that you complete your answers by drawing a line clearly through the answer box.
- Please read the instructions on page 2 carefully and ensure that you complete your answers on the answer sheet correctly.

Information about the question booklets

- The page number is in the top corner of each page.
- The title of each section is provided on the top line of each page.
- The timings for each section are shown on the example pages.

Instructions at the bottom of the pages inform you:

- If you can continue to the next page
- When you should wait for instructions before you turn the page
- When you have reached the end of a section and you should wait for instructions.

The following symbols and phrases are used in the assessment question booklets.

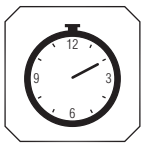

Symbol Description:

Time allowed for the section.

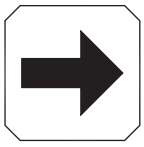

Symbol Description:

Go to the next page.

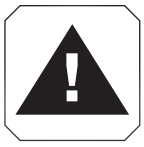

Symbol Description:

Do not turn the page until you are told to do so.

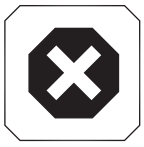

Symbol Description:

Stop working and await instructions.

The testing process

- There is one test paper, administered in about one hour and thirty minutes.
- Instructions are provided by a prepared audio soundtrack.
- Before the assessment begins, candidates are asked to write their full name on their question booklet.
- Candidates are asked to check that their personal details on the front page of their answer sheet, including date of birth, are correct and to write their full name in the box provided. Candidates are asked to raise their hand to notify an invigilator if there are any corrections to be made.
- The paper comprises several individually timed sections.
- There are examples describing how to answer the questions at the start of each section.
- Example questions are numbered using Roman numerals from i up to vi. The numbers are pronounced on the audio soundtrack as follows:

  i means one **ii means two** **iii means three** **iv means four** **v means five** **vi means six**

- Within each section, candidates can refer back to the examples page as often as they wish.
- Before each section starts, the candidates will be told the time available for the section.

Equipment required for the assessment

- Candidates will need an HB pencil, an eraser and a pencil sharpener.

Candidates will **NOT** be allowed to use the following:

- A ruler, a calculator, scrap paper, a protractor, mobile phone, recording equipment or study notes.

Answering the questions

- All answers are to be completed on the **separate answer sheet**. Answers should **not** be written on the question booklet. Question booklets will not be marked.
- Mark your answer by drawing a line clearly across the appropriate box.

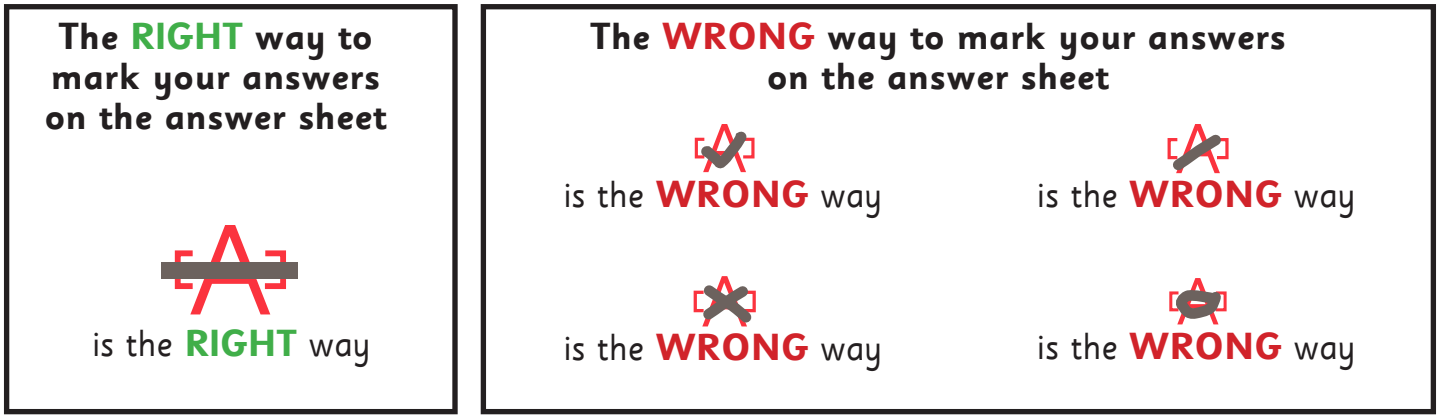

- Mark only one answer for each question. The right and wrong ways to answer the questions are shown below:

- The right way to mark your answer sheet, as shown above, is to draw a straight line all the way across the box. It is important that you do not mark your answers in any other way as the computer will only be able to scan an answer which has been marked in this way.
- Candidates will be given a reminder of the right way to mark their answers at the top of their answer sheet.
- Always use an HB pencil to answer the questions. Rub out any errors, do not cross them out.
- Candidates can use the question booklet for rough working, but should not write any working out on the answer sheet.
- Candidates should attempt to answer as many questions as they can. If they find a question that they cannot answer, they should move on to the next question until they reach the end of the section.
- If there is time left at the end of a section, candidates should go back and answer any questions they have missed, but within that section only.

Candidates can use the example answer sheet on page 9 to answer the following questions.

Questions that test Verbal Ability

Reading

In each of the following sentences, there is a word missing. Please complete each sentence by selecting one word from the options A-E. Mark your answer on the answer sheet.

A	B	C	D	E
quiet	visit	people	hotel	tourist

Buckingham Palace is one of the most famous **Example i** attractions in London.

The correct answer is E, tourist. The answer E has been marked for you on the answer sheet on page 7.

A	B	C	D	E
demolish	notice	celebrate	find	show

Alisha was organising a surprise party to Question **1** Grandpa's birthday.

Mark your answer on the answer sheet.

A	B	C	D	E
contain	make	persuade	represent	detail

Ananya was excited to be chosen to Question **2** her school at the athletics competition.

Mark your answer on the answer sheet.

Comprehension

Carefully read through the passage of writing and answer the questions that follow. Mark your answer on the answer sheet by choosing one of the options A-D.

Mother's Day probably has its origins in Greek or Roman times. In more recent centuries, it has marked occasions when servants were granted an afternoon off work to visit their mothers. A commercial element has added a contemporary twist to the tradition with the advent of Mother's Day cards.

Example i

When does the passage suggest that the tradition of Mother's Day began?

A No-one can guess when it may have started.

B It is a modern invention.

C It is likely to date back to Ancient Rome or Greece.

D Last century, when servants were given time off work to see their mothers.

The correct answer is C. The answer C has been marked for you on the answer sheet.

---

1 What does the author say about the effect of Mother's Day cards on this tradition?

A They provide a money-making opportunity.

B They have brightened up the celebrations.

C They have twisted the real meaning of Mother's Day.

D They are not necessary for this historic celebration.

Mark your answer on the answer sheet.

---

2 Why might Mother's Day have originated from spring festivals?

A Because all mothers like springtime.

B Because the Romans definitely invented Mother's Day.

C Because springtime and mothers are associated with new life.

D Because Mother's Day cards have flowers on them.

Mark your answer on the answer sheet.

Word Choice

Select the word that means the **OPPOSITE** of the word on the left. Mark your answer on the answer sheet by choosing one of the options A-E.

Example i	A	B	C	D	E
enormous	cheap	tiny	lively	terrible	happy

The correct answer is B, tiny. The answer B has been marked for you on the answer sheet.

	A	B	C	D	E
1 adore	despise	insist	avoid	finish	shout

Mark your answer on the answer sheet.

	A	B	C	D	E
2 decline	believe	discover	control	accept	suggest

Mark your answer on the answer sheet.

Questions that test Numerical Ability

Maths 1

Example i

Jane is driving from Manchester to Birmingham, when she sees a road sign.

The road sign says

Birmingham 49 miles

The distance from Manchester to Birmingham is 87 miles. How many miles has she already driven?

The answer is 38. The answer 38 has been completed for you on your answer sheet.

The number 38 is written in the top boxes and the corresponding digits are marked below.

---

1 A shop sells DVDs priced from £5 to £7 each. The sale offers three DVDs for a total of £14.

What is the maximum saving, in pounds, someone can make if they buy three DVDs in the sale, compared with buying them at the standard individual price?

Complete the answer on the answer sheet.

---

2 I think of a number N. I add 10 to N and then multiply the answer by 4. The result is 600. What is the number N that I first thought of?

Complete the answer on the answer sheet.

---

3 Malik buys a shirt for £12.99 and a jumper for £9.75. What is the cost of his shopping?

Complete the answer on the answer sheet.

---

4 In a survey of Year 6 pupils, 25% said their favourite colour was red. If 16 pupils said red, how many pupils are there in Year 6?

Complete the answer on the answer sheet.

Maths 2

Sports Day

Name	Gender	100m race Time (seconds)	Ball throw Distance (metres)	110 metre hurdle race Time (seconds)	Javelin throw Distance (metres)
Kirsty	Girl	25	2.5	35	2.9
Tariq	Boy	18	3.1	39	2.1
James	Boy	21	3.4	45	3.7
Jade	Girl	23	2.8	35	2.8
Samantha	Girl	27	3.6	37	3.5
Maisie	Girl	29	3.4	36	3.8

A	B	C	D	E	F
Kirsty	Tariq	James	Jade	Samantha	Maisie

Examples i and ii

Example i threw the ball the furthest distance and **Example ii** threw the ball the shortest distance.

The correct answer for **Example i** is E, Samantha.

The answer E has been marked for you on the answer sheet.

The correct answer for **Example ii** is A, Kirsty.

The answer A has also been marked for you on the answer sheet.

Now complete the following questions, taking care that you mark your answers on the answer sheet on a separate line for each question number.

Question **1** was the fastest girl and Question **2** was the fastest boy in the 100m race.

Mark your answers on the answer sheet.

Question **3** threw the furthest combined distance in the ball and javelin throw. Question **4** had the slowest combined 100m race and 110m hurdle race.

Mark your answers on the answer sheet.

Questions that test Non-verbal Ability

Pictures

There is a set of pictures on the left with a missing picture shown by a question mark.
Pick one of the pictures from the right to complete the set.

Example i

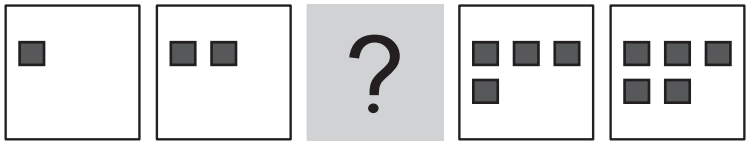

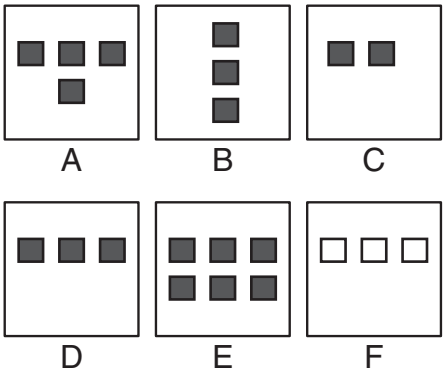

The correct answer is D.
The answer D has been marked for you on the answer sheet.

Example ii

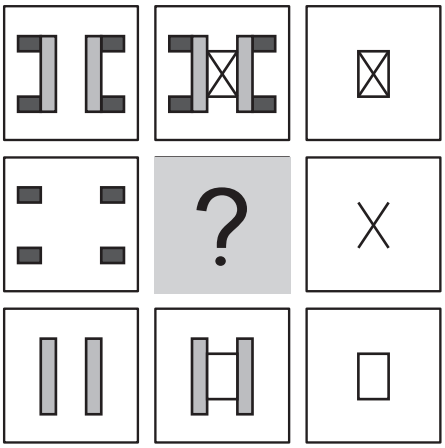

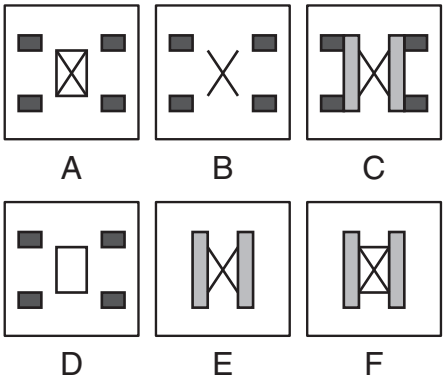

The correct answer is B.
The answer B has been marked for you on the answer sheet.

1

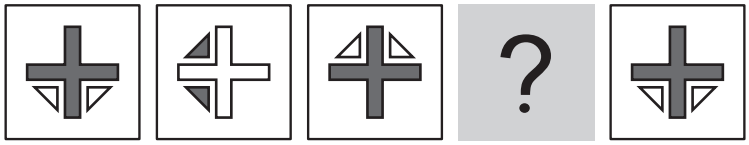

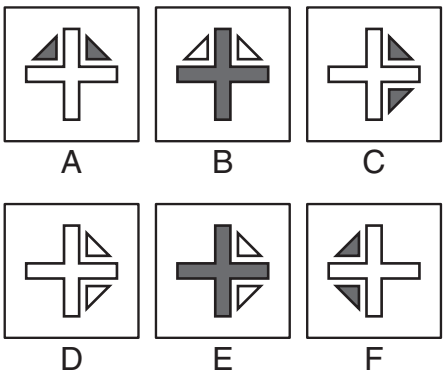

Mark your answer on the answer sheet.

2

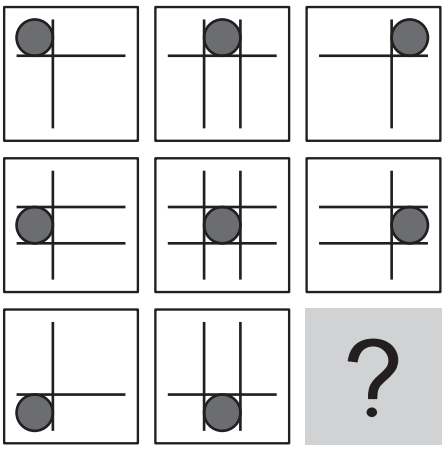

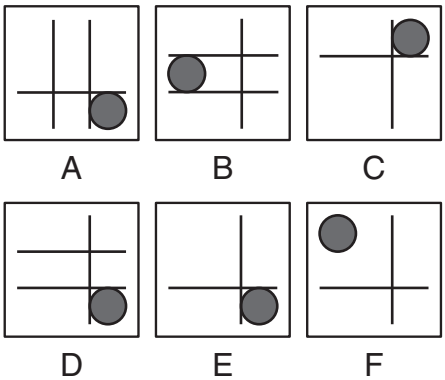

Mark your answer on the answer sheet.

Entrance Test

The London 11+ Consortium

Exam No: 12345678	DfE Number: 1234567
Name: Forename(s) Surname	
Date of Birth: DD/MM/YYYY	Date of Test: DD/MM/YYYY
Current School: School Name	
Session: Room and time	

Please write your name here:

Do not write outside the box.

Instructions

1. Check that you are marking the answer for the correct question number.
2. Mark ONE answer only for each question in your test booklet.
3. Use an HB pencil and rub out any errors thoroughly.

Remember, you must mark the answers the RIGHT way like this: ~~A~~ For example: ~~A~~ B C D

Reading

Example page 3

i	A	B	C	D	~~E~~

Questions page 3

1	A	B	C	D	E
2	A	B	C	D	E

This is how you should complete your answer.

Comprehension

Example page 4

i	A	B	~~C~~	D

Questions page 4

1	A	B	C	D
2	A	B	C	D

Word Choice

Example page 5

i	A	~~B~~	C	D	E

Questions page 5

1	A	B	C	D	E
2	A	B	C	D	E

Remember to mark your answer in the boxes.

Maths 1

Example page 6

i

3	8
0	0
1	1
2	2
~~3~~	3
4	4
5	5
6	6
7	7
8	~~8~~
9	9

Questions page 6

1

0	0
1	1
2	2
3	3
4	4
5	5
6	6
7	7
8	8
9	9

2

0	0	0
1	1	1
2	2	2
3	3	3
4	4	4
5	5	5
6	6	6
7	7	7
8	8	8
9	9	9

3

		.		
0	0		0	0
1	1		1	1
2	2		2	2
3	3		3	3
4	4		4	4
5	5		5	5
6	6		6	6
7	7		7	7
8	8		8	8
9	9		9	9

4

0	0
1	1
2	2
3	3
4	4
5	5
6	6
7	7
8	8
9	9

Maths 2

Examples page 7

i	A	B	C	D	~~E~~	F
ii	~~A~~	B	C	D	E	F

Questions page 7

1	A	B	C	D	E	F
2	A	B	C	D	E	F
3	A	B	C	D	E	F
4	A	B	C	D	E	F

Remember to check the question number when marking your answer.

Pictures

Examples page 8

i	A	B	C	~~D~~	E	F
ii	A	~~B~~	C	D	E	F

Questions page 8

1	A	B	C	D	E	F
2	A	B	C	D	E	F

The correct answers are printed on the reverse of this answer sheet.

Answers

Reading	Comprehension	Word Choice	Maths 1	Maths 2	Pictures
1. C	1. A	1. A	1. 07	1. D	1. C
2. D	2. C	2. D	2. 140	2. B	2. E
			3. 22.74	3. F	
			4. 64	4. C	

Frequently Asked Questions

What should I do if I make a mistake when completing the answer sheet?

- If you change your mind about an answer, rub it out thoroughly and mark your new answer clearly.
- If you have mistakenly marked your answers on the wrong question numbers or if you have completed the wrong section, please raise your hand and a teacher or invigilator will advise you.
- You will not be given extra time to correct mistakes.

For questions like those in the Maths 1 section, do I need to mark my answer as well as writing the numbers?

- Yes, it is very important that you mark the boxes, as it is the marks which will be scanned by a computer.

For questions like those in the Maths 1 section, does it matter which column I write and mark my answer in?

- Yes, when you answer questions like these, please make sure that you answer in tens and units. For example, if you wanted to write the answer ‘8’, you would need to write ‘08’ in the top boxes and mark the digits in the boxes underneath.

e.g.

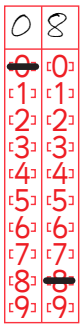

If a question has two or more parts, do I mark my answer on the same line on the answer sheet?

- No, on the answer sheet, each question has a separate question number. On the answer sheet you need to mark your answer for each part next to its corresponding question number, as shown in the Maths 2 section.

This page has been left blank.